Numicon Shapes Number Bonds of 5 Missing Numbers

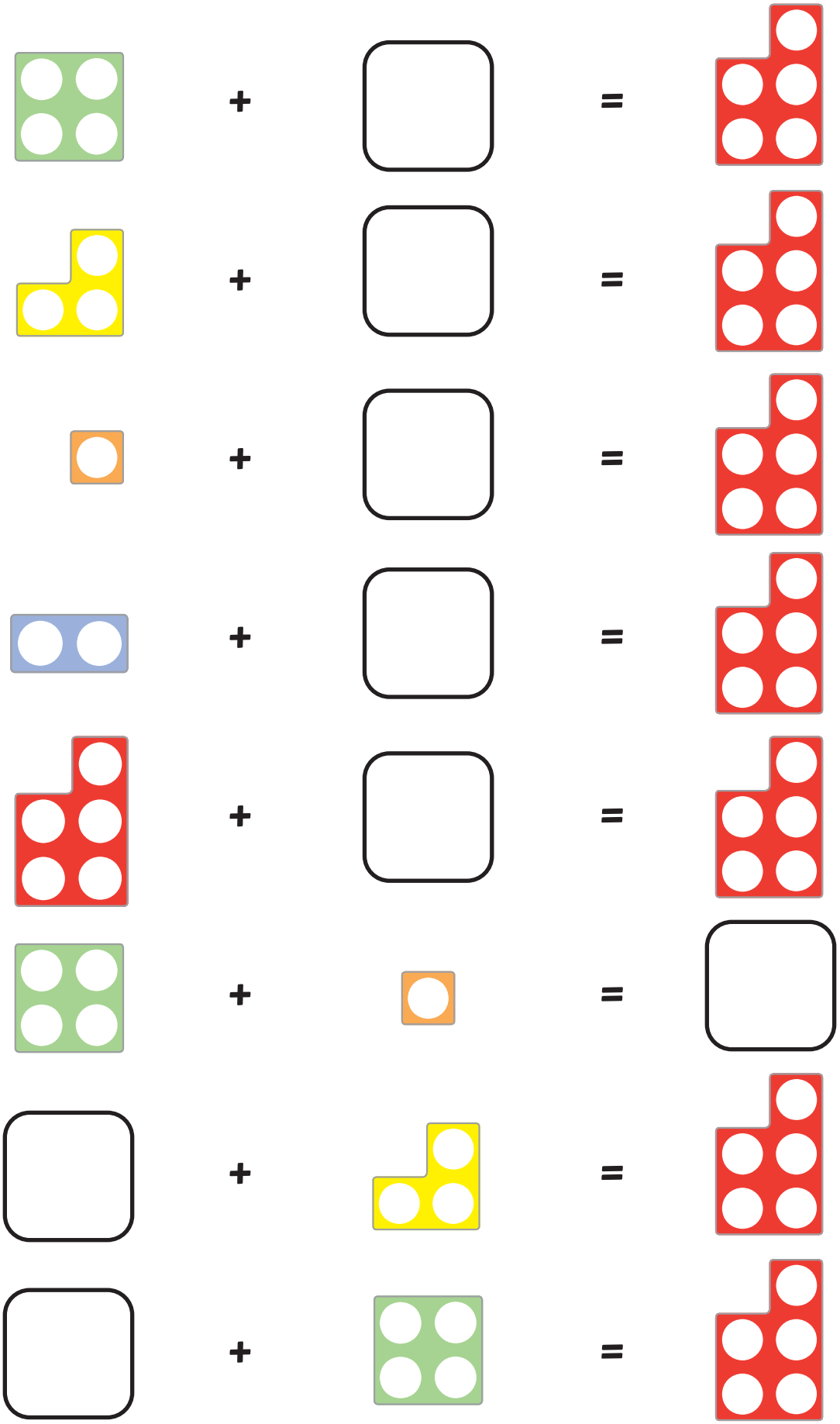

Use the Numicon Shapes to work out and write the missing number in each box.

visit twinkl.com

visit oxfordprimary.co.uk/numicon-apparatus

Numicon is a registered trade mark © Oxford University Press.